Worksheet
Rotation of Tasks for Solving Linear Systems

Name_____
Name_____
Name_____

Each person in your group is to solve the three problems by using a different method for each problem. Prepare your answer on your scrap paper. When all members of the group agree on the answer, transfer you answers to the group sheet which will be collected. Sign below each of your answers.

1. $x + y = 8$ and $x - y = 4$

Solve by substitution	Solve by add/subtract	Solve by graphing
		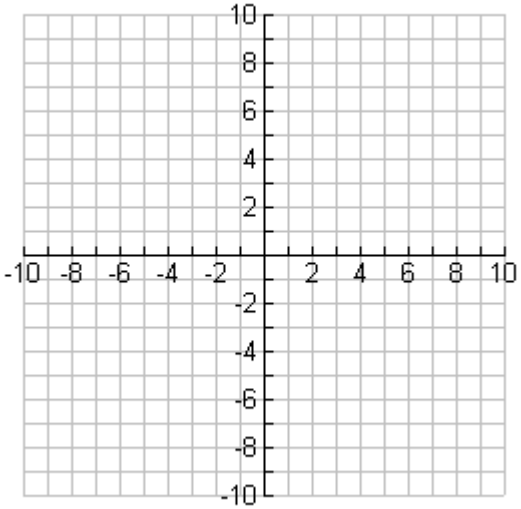

2. $6x + 3y = 8$ and $6x + 9y = 4$

Solve by substitution	Solve by add/subtract	Solve by graphing
		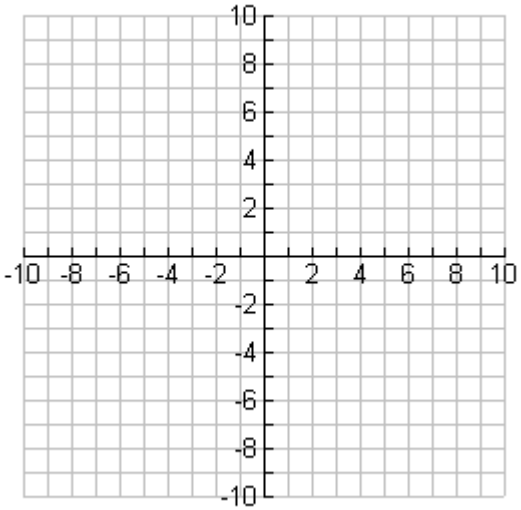

Copyright © Regents Exam Prep Center

3. $6x + 5y = 1$ and $y = 1 - 2x$

Solve by substitution	Solve by add/subtract	Solve by graphing
		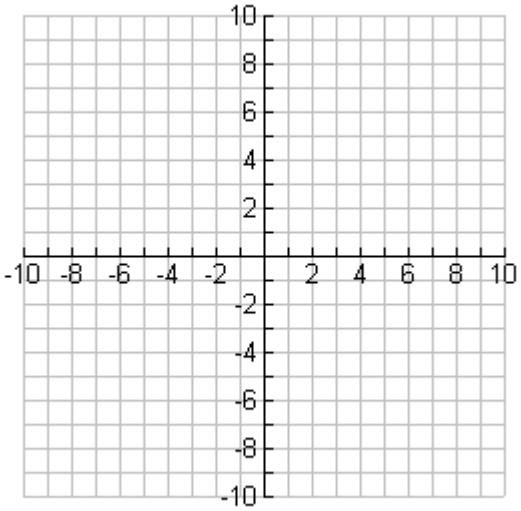

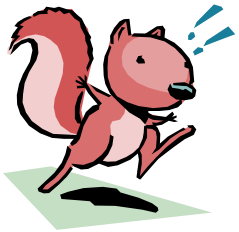

You did it!! Hand this baby in!!

Copyright © Regents Exam Prep Center