Printable Created on 2016-04-13 Serial # 2218729

Standard: 7.NS.1B-1.2 - Students must know when adding a positive number the…

1.

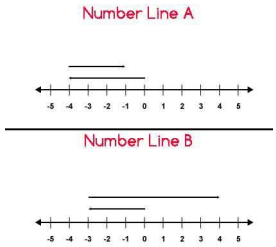

Which number line correctly represents the problem below? -3 + 7

Choose one: [A | B]

2.

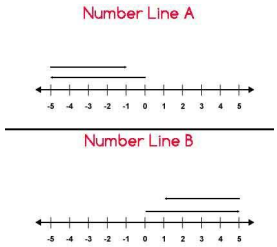

Which number line correctly represents the problem below? -5 + 4

Choose one: [A | B]

3.

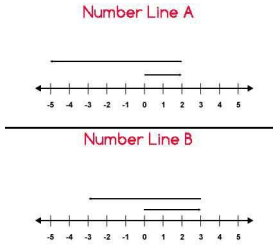

Which number line correctly represents the problem below? 2 + (-7)

Choose one: [A | B]

4.

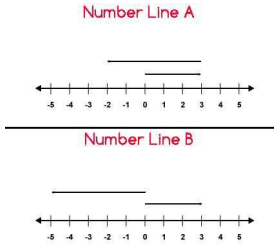

Which number line correctly represents the problem below? 3 + (-5)

Choose one: [A | B]

5.

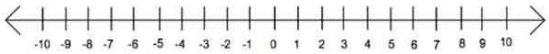

Carina is trying to determine the sum of 4 and 3 using the number line below. She starts at 0, and then moves 4 to the right. What should she do next?

Choose one: [3 to the left | 3 to the right]

6.

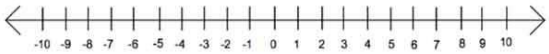

Sanya is trying to determine the sum of 1 and -6 using the number line below. She starts at 0, and then moves 1 to the right. What should she do next?

Choose one: [6 to the left | 6 to the right]

7.

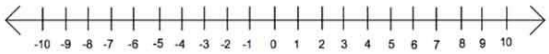

Taylor is trying to determine the sum of 3 and -4 using the number line below. She starts at 0, and then moves 3 to the right. What should she do next?

Choose one: [4 to the left | 4 to the right]

8.

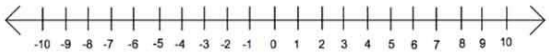

Victoria is trying to determine the sum of 2 and -7 using the number line below. She starts at 0, and then moves 2 to the right. What should she do next?

Choose one: [7 to the left | 7 to the right]

For individualized worksheets for every learner, visit frontrowed.com!

Answer Key

Printable

Created on 2016-04-13

Serial # 2218729

1. B	**2.** A	**3.** A	**4.** A
5. 3 to the right	**6.** 6 to the left	**7.** 4 to the left	**8.** 7 to the left

For individualized worksheets for every learner, visit frontrowed.com!